Problema915: Nombra los siguientes alcanos:

a) 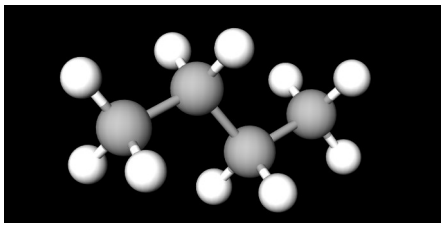	b) 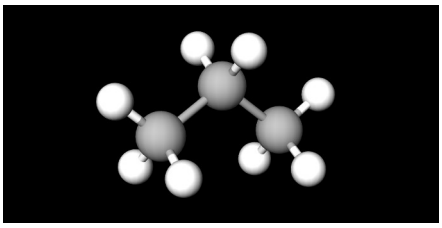
c) 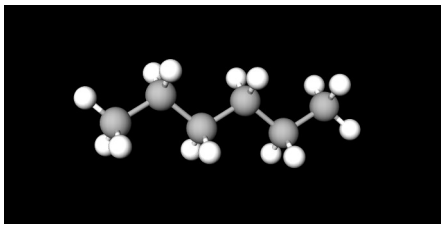	d) 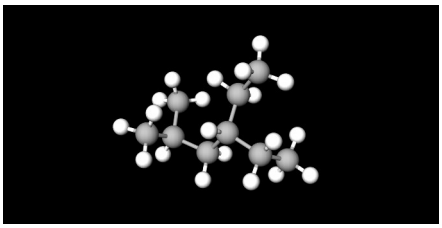
e) 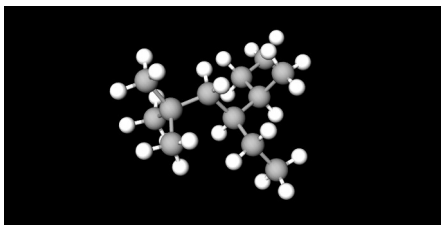	f) 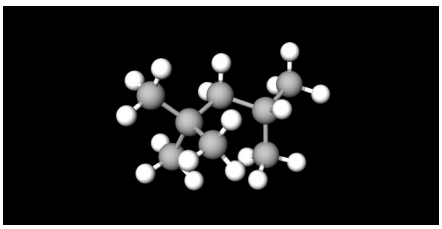

a) $CH_3-CH_2-CH_2-CH_3$ Butano

b) $CH_3-CH_2-CH_3$ Propano

c) $CH_3-CH_2-CH_2-CH_2-CH_3$ Pentano

d) $CH_3-CH(CH_3)-CH_2-CH(CH_2-CH_3)-CH_2-CH_3$ 4-etil-2-metilhexano

e) $CH_3-C(CH_3)(CH_3)-CH_2-CH(CH_2-CH_3)-CH(CH_3)-CH_2-CH_3$ 4-etil-2,2,5-trimetilheptano

f) $CH_3-C(CH_3)(CH_3)-CH_2-CH(CH_3)-CH_3$ 2,2,4-trimetilpentano