Problema 511: Completa la siguiente tabla:

FUNCIÓN	GRUPO FUNCIONAL
Alcanos	No tiene
Alquenos	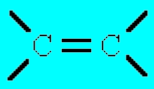
Alquinos	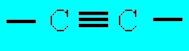
Alcoholes	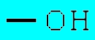
Éteres	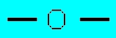
Aldehídos	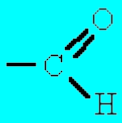
Cetonas	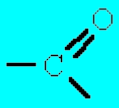
Ácidos carboxílicos	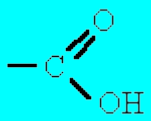
Ésteres	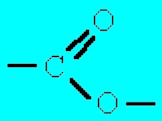
Aminas	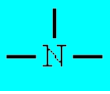